Unit 8

Revenue
Cáin agus Custaim na hÉireann
Irish Tax and Customs

Shadow Economy, Compliance and Criminal Assets Bureau (CAB)

Student Activity Worksheet 1

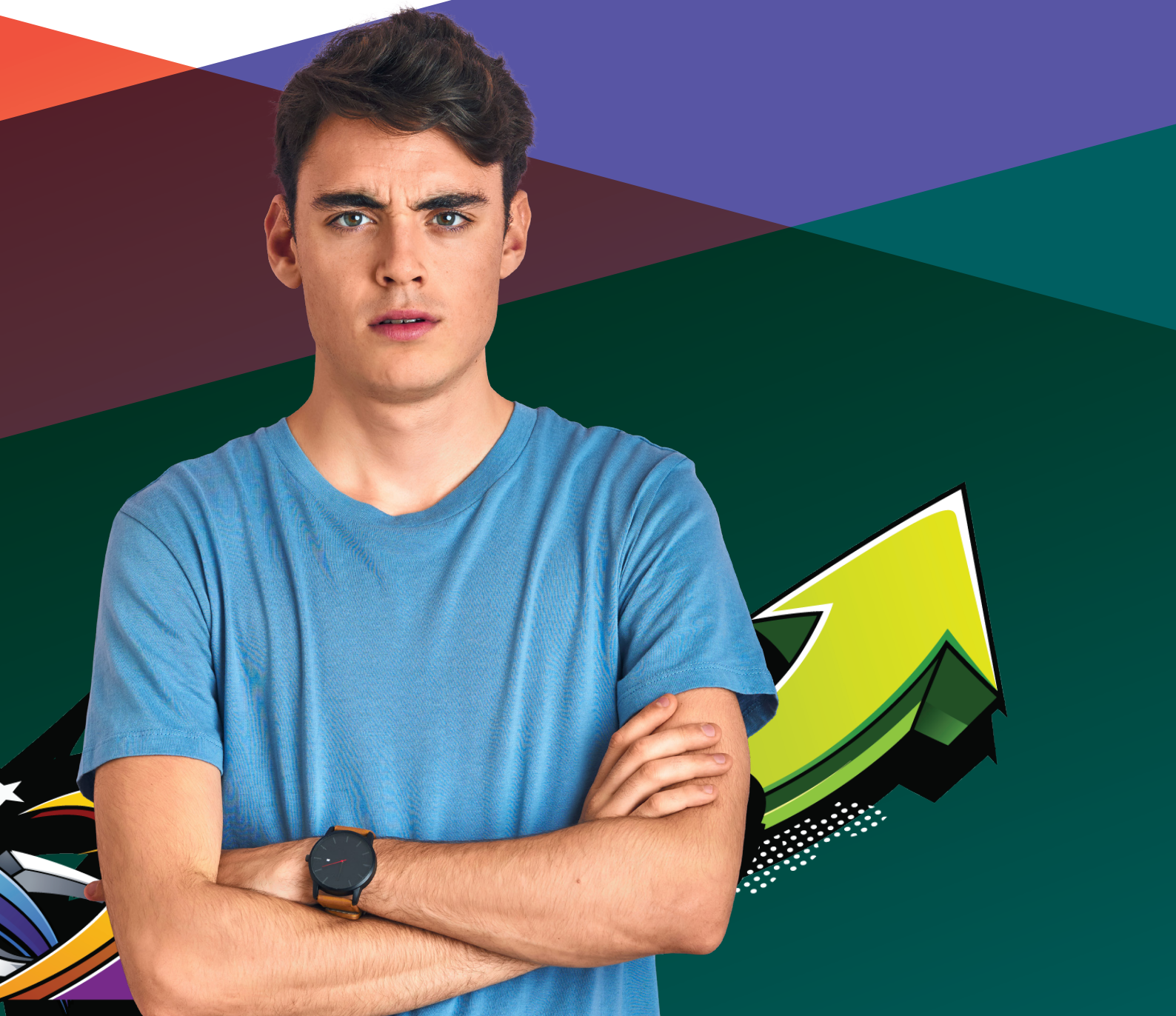

Activity 1

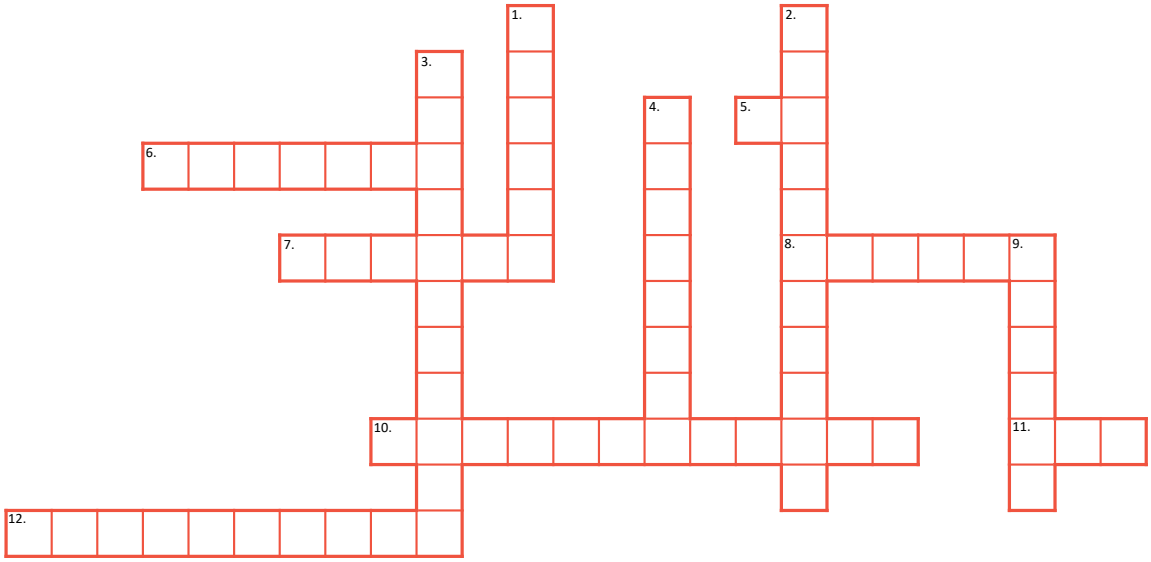

Read the clues below and complete the following crossword based on the content of Unit 7: Customs.

Activity 1

Unit 7 – Retrieval Practice

Revenue
Cáin agus Custaim na hÉireann
Irish Tax and Customs

- Using the clues provided on Unit 8: Student Activity Worksheet 1, complete the following crossword

3

Across

5. A political and economic union of 27 member states (2)
6. A government agency that regulates the flow of goods into and out of a country (7)
7. When goods and services are brought into one country from another country for sale (6)
8. When goods and services are produced in one country and sold in another country (6)
10. A common system of customs duties on products imported from outside the EU (7,5)
11. A tax on goods and services paid by the end consumer (3)
12. A tax used to discourage consumption (6,4)

Down

1. The withdrawal of the UK from the EU (6)
2. An imitation product (11)
3. A tax paid on imports from outside the EU (7,4)
4. A location for customs checks (8)
9. The number of stars on the EU flag (6)

Activity 2

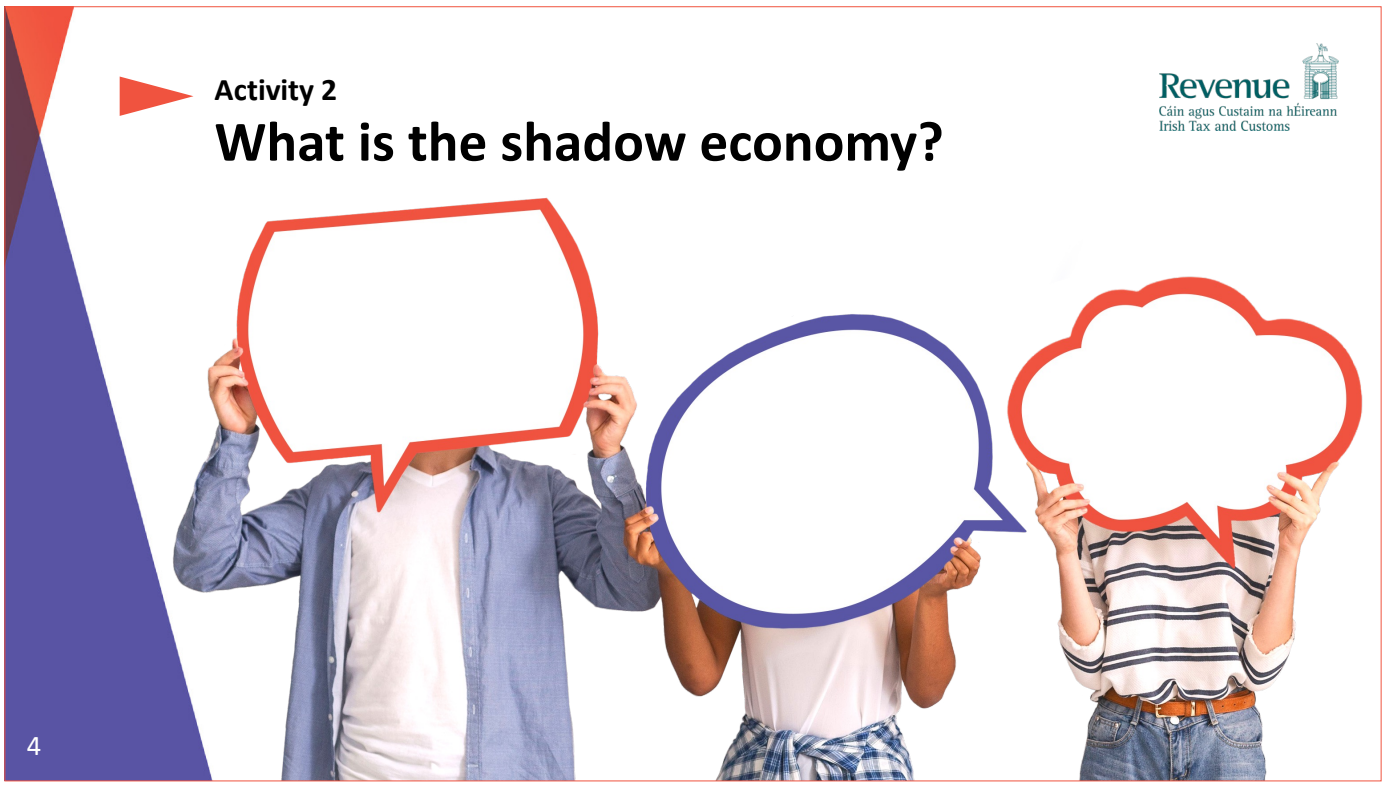

Working in pairs/groups, discuss the following question and note your answers in the spaces below.

Activity 3

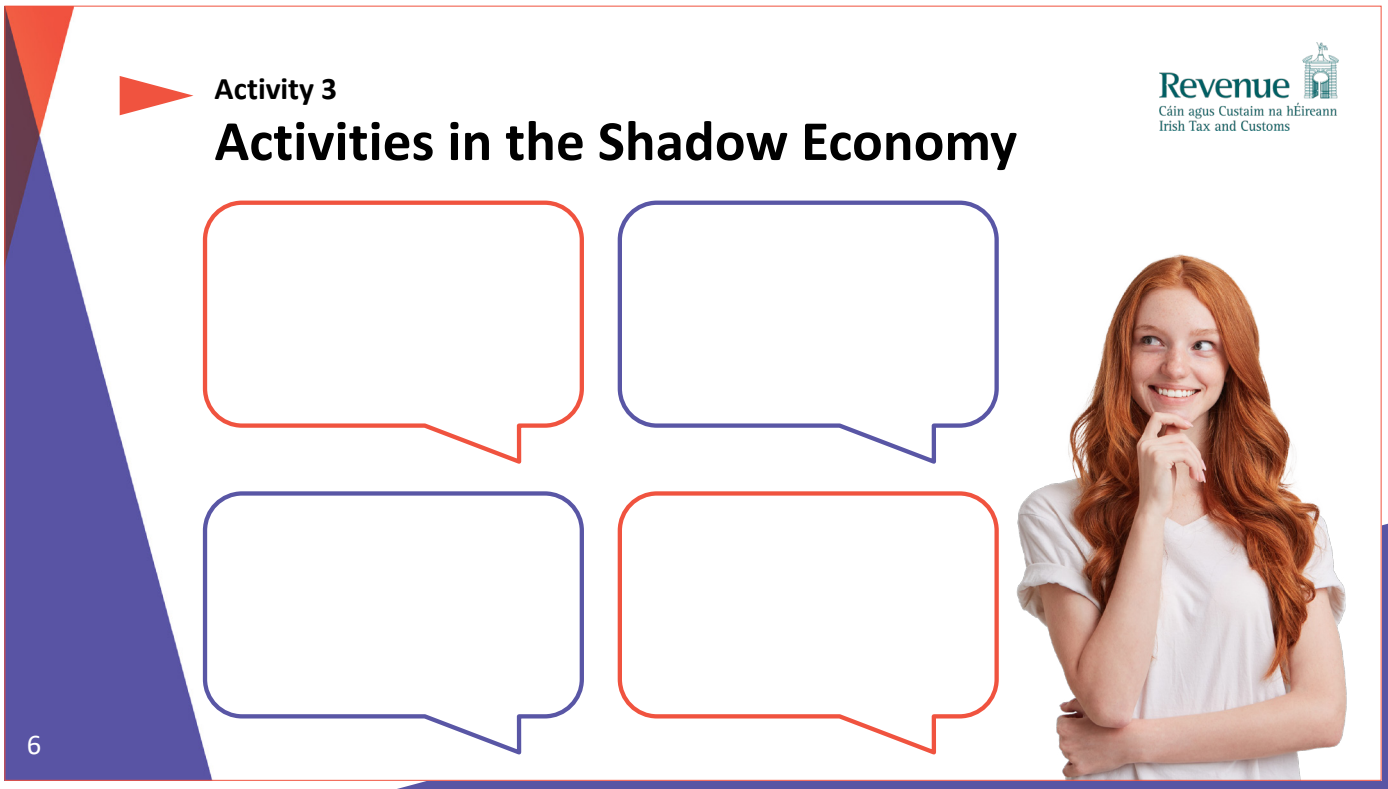

Falsely claiming Jobseeker's Benefit while working is an example of a shadow economy activity. Identify other examples of shadow economy activities.

Activity 4

Read the following statements and indicate whether the activity is part of / not a part of the shadow economy.

Statement	Part of the shadow economy	Not part of the shadow economy
1. Purchasing counterfeit goods from a market stall		
2. Declaring all of your income, including cash in hand, on your annual tax return		
3. Purchasing event tickets from official sources		
4. Paying for a hair cut in your own property in cash		
5. Smuggling products into Ireland without paying the appropriate taxes		
6. Carrying out 'nixers'		
7. Paying a mechanic to fix your vehicle at an authorised premises and receive a business receipt for work undertaken		
8. Working or running a business while claiming Job Seeker's Benefit		
9. Non-operation of the Value Added Tax system		
10. Ensuring you receive an invoice for all works completed by a carpenter on your property		

Activity 5

In pairs / groups discuss why Patrick has more disposable income than you and any possible implications for Patrick to consider if his agreement with his employer continues.

Activity 5

Shadow Economy

Revenue
Cáin agus Custaim na hÉireann
Irish Tax and Customs

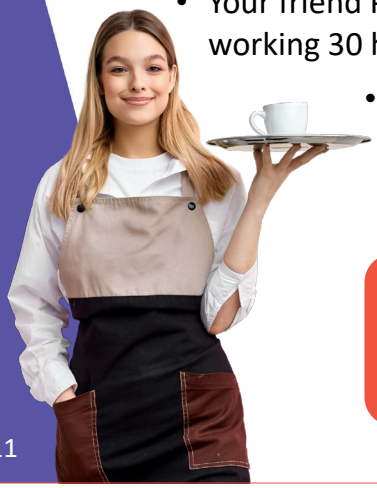

- You started your first job in a local restaurant, working 30 hours a week for minimum wage.

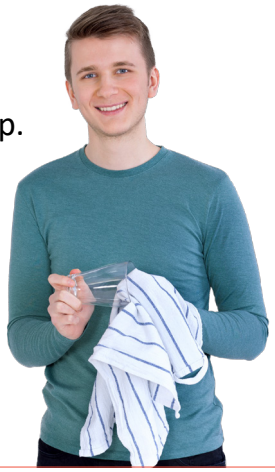

- Your friend Patrick also started working, in a local pub, working 30 hours a week for minimum wage.
- Patrick mentions that his employment is 'off-the-books' and he does not receive a payslip. He has more disposable income than you.

Discuss why Patrick has more disposable income. Are there any implications for Patrick to consider if this agreement with his employer continues?

11

Activity 6

Think about the impact that shadow economy activities have on the Irish economy. Share your thoughts with your partner / in your group and note them in the spaces provided.

Activity 6

What are the effects of shadow economy activities on the Irish economy?

Revenue
Cáin agus Custaim na hÉireann
Irish Tax and Customs

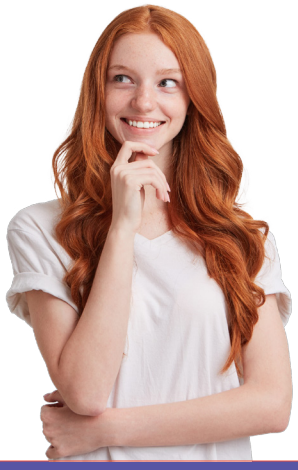

12

Activity 7

In pairs / groups, discuss the consequences for individuals who undertake activities in the shadow economy. Record these potential consequences in the spaces provided.

Activity 7

What are the consequences for an individual carrying out shadow economy activities?

Revenue
Cáin agus Custaim na hÉireann
Irish Tax and Customs

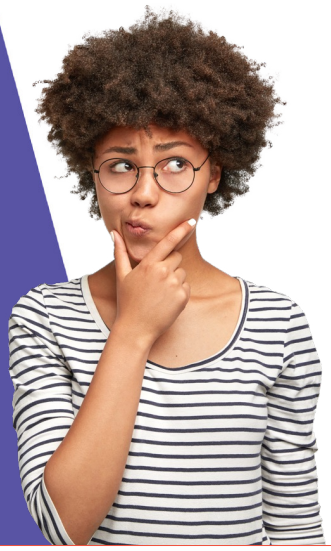

17

Activity 8

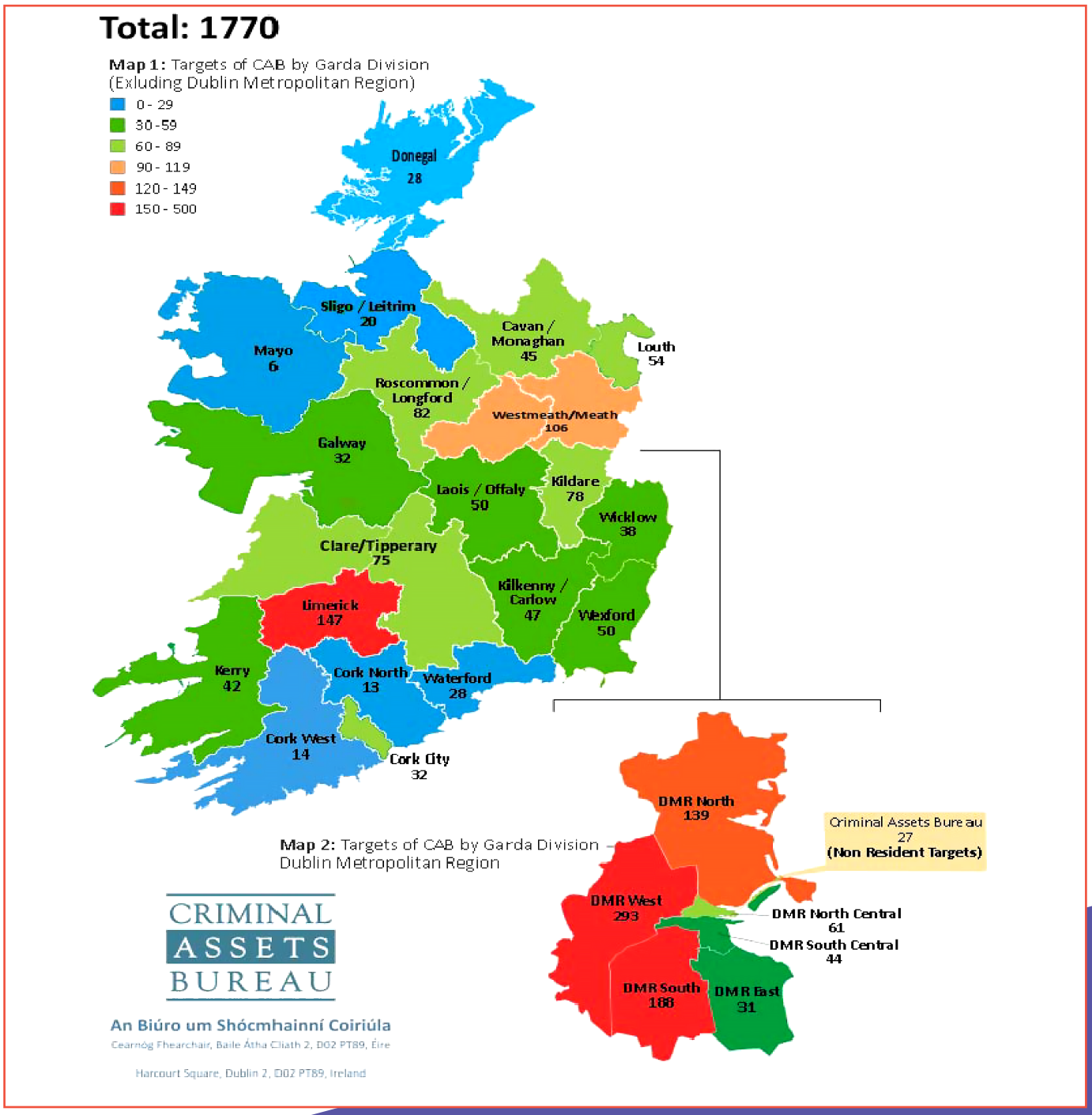

Examine the following diagram and answer the questions below. Don't forget to show your workings.

Geographic Distribution of Targets Under Investigation (End December 2021)

Calculate the percentage of cases in the following counties:

Country	Percentage
Limerick	
Mayo	
Wexford	
DMR South	
DMR West	